W: TRAINING.LVSDESIGNS.CO.UK
E: TRAINING@LVSDESIGNS.CO.UK
M: 07932 798 715

LVS DESIGNS Training Numeracy assessment

Learner name:

1. You need to park your car. This costs 50p.

Which single coin do you use to pay?

A	B	C	D
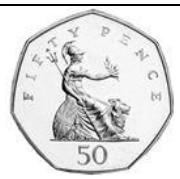	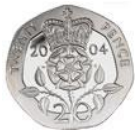	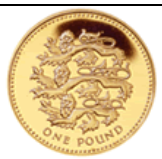	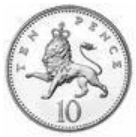

Answer:

2. You have to move some chairs and need to work out their weight. The chairs are shown below.

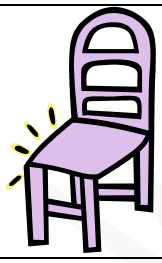	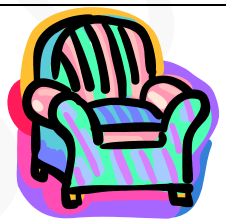	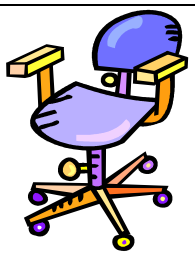
X = 2kg	**Y = 5kg**	**Z = 3kg**

Which statement is correct?

A. Z is heavier than Y
B. Y is lighter than X
C. X is heavier than Y.
D. X is lighter than Y

Write A, B, C or D in the answer box.

3.

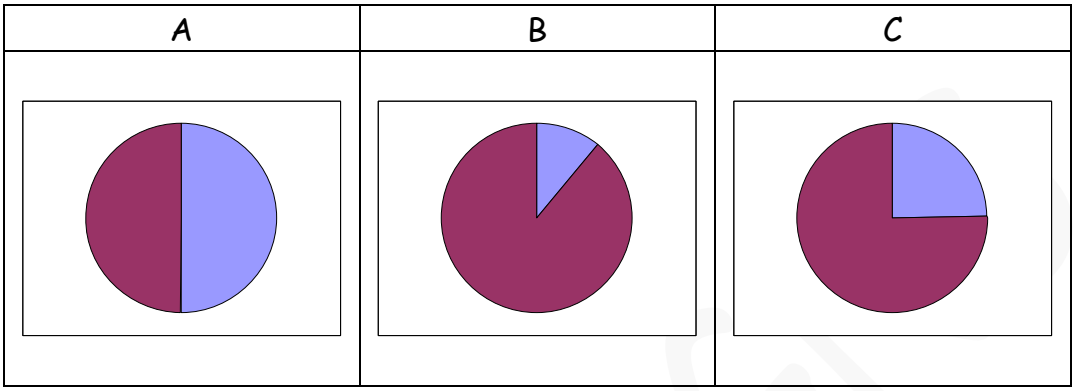

It's your birthday and eight people share a cake equally.

Which picture shows your portion?

Answer:

4.

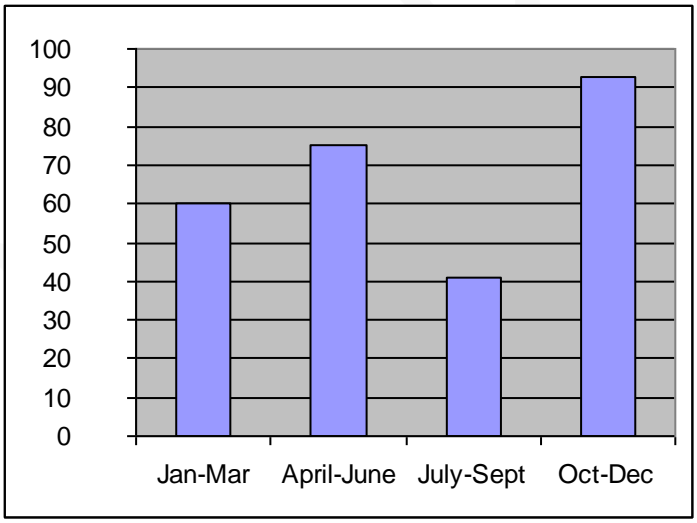

The chart shows how many patients a doctor saw in 2006.

In which quarter did the doctor see the fewest patients?

Answer:

5.

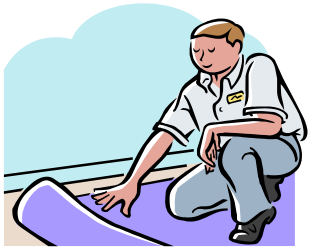

You measure a piece of wood. It is 50 cm long. What fraction of a metre is this?

Write A, B, or C in the answer box.

A. 1/50
B. 1/2
C. 1/4

Answer

6. Your weekly wages are £250.00.

You have to pay the following every week:

Rent	£95.00
Travel	£17.00
Food	£45.00

How much of your wages will you have left each week?

Answer:

7.

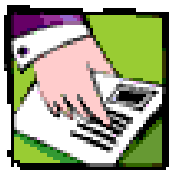

You need to sort 600 letters in half an hour.

How many would you sort in an hour?

Answer:

8.

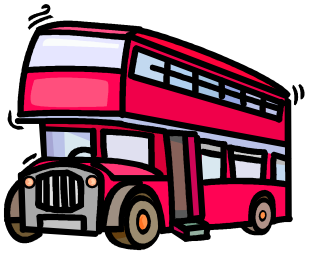

Your bus fare is 30 pence to get to work and 30 pence to get back. How much change will you have left from £1.00 each day?

Answer:

9. The table below shows the number of drills a company sold in 2005.

No. of drills sold	1st Quarter	2nd Quarter	3rd Quarter	4th Quarter
	200	250	350	200

What is the average number of drills sold per quarter during 2005?

Write A, B, C or D in the answer box.

A. 200
B. 250
C. 300
D. 350

Answer

10. Use the chart below. What is the distance from Wembley to Kilburn?

	Willesden	Wembley	Kilburn	Harlesden	Park Royal
Willesden		3	2	1	2.5
Wembley	3		5	2	1
Kilburn	2	5		3.5	4
Harlesden	1	2	3.5		0.5
Park Royal	2.5	1	4	0.5	

A. 1
B. 3.5
C. 4
D. 5

Write A, B, C or D in the answer box.

11. You earn £140.00 per week, before tax and national insurance of £61.00.

When you get paid, how much money will you receive?

Answer:

12.

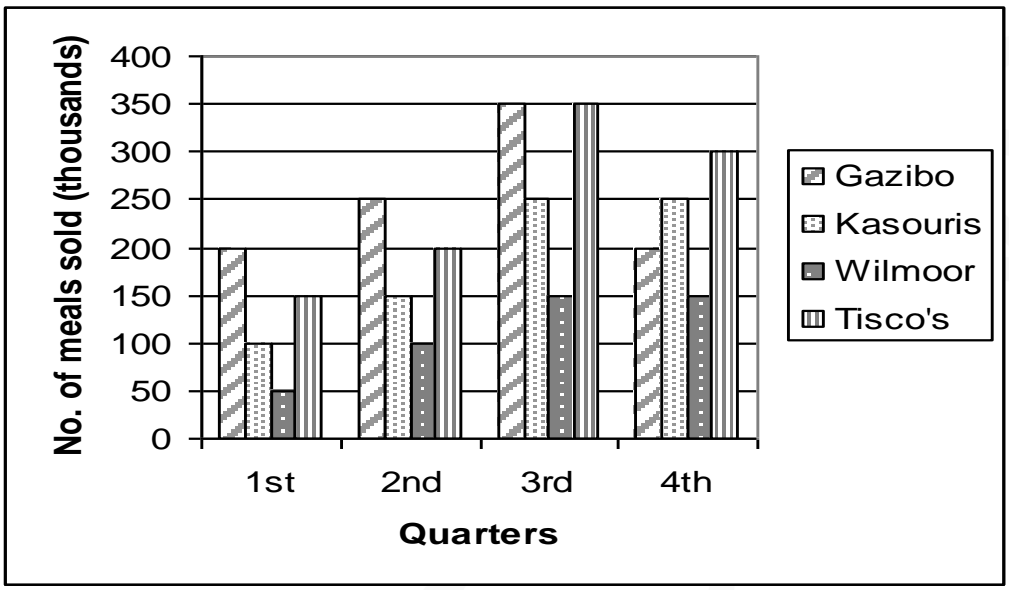

The chart below shows the number of ready meals sold by different firms in 2005.

NUMBER OF READY MEALS SOLD IN 2005

Which firm has the largest variation in the number of ready meals sold?

A Gazibo
B Kasouris
C Wilmoor
D Tisco's

Write A, B, C or D in the box.